Geometry

Name : ..... Class : .....

Score : .....

Identify the following shapes

1.	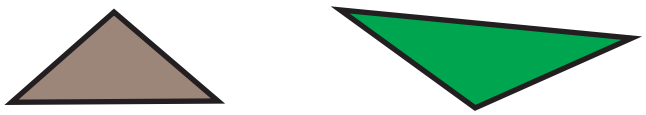	
2.	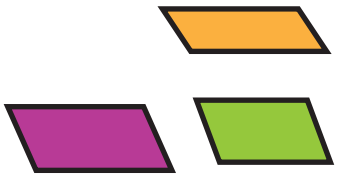	
3.	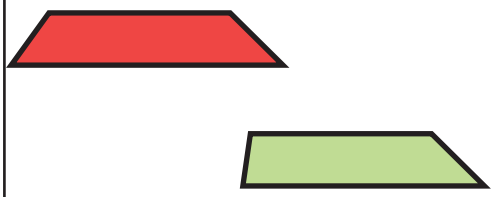	
4.	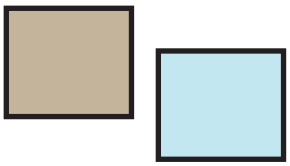	
5.	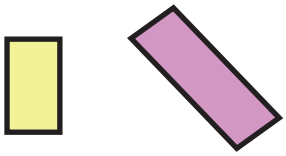	
6.	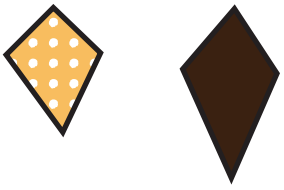	

www.math4children.com

Copy rights: www.math4children.com, Authors . Mphoweh Jude & Futonge Kisito
Email : mphowehnzembayie@gmail.com